Name:_____ Class:_____

Problem Solving: Addition

Find the total.

A. 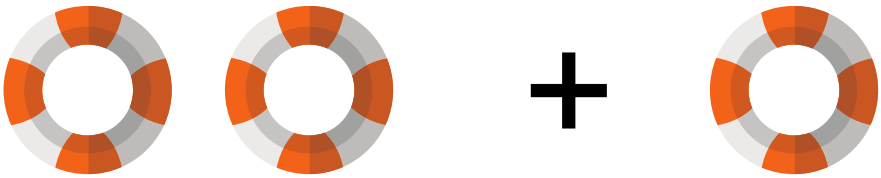 = _____

B. 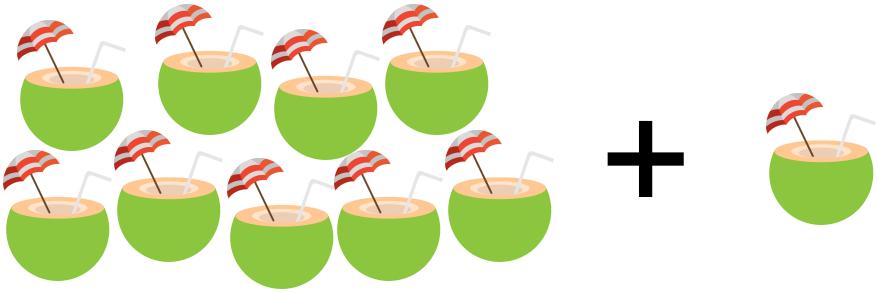 = _____

C. 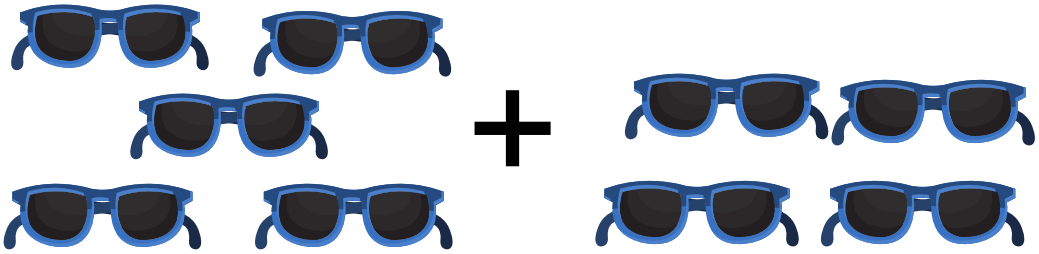 = _____

D. 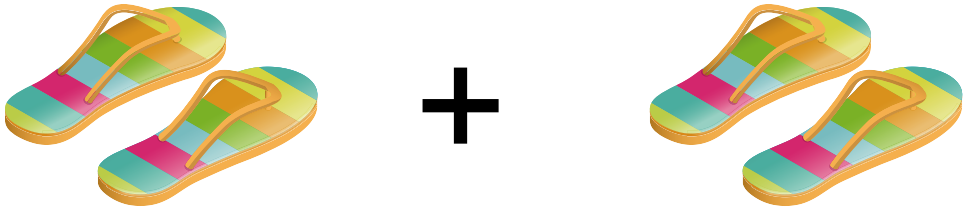 = _____

E. 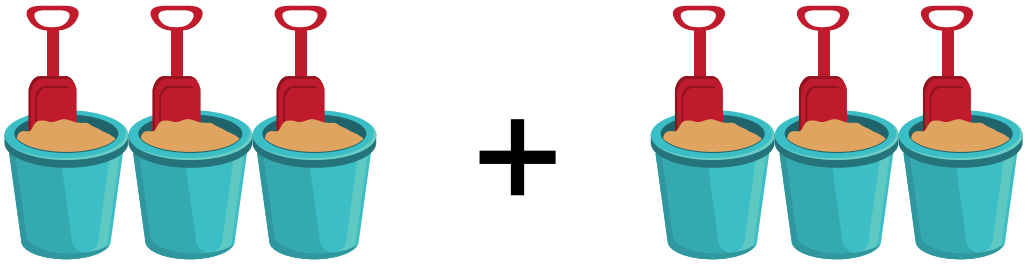 = _____