Name:_____ Class:_____

Problem Solving: Addition

Find the total.

A.

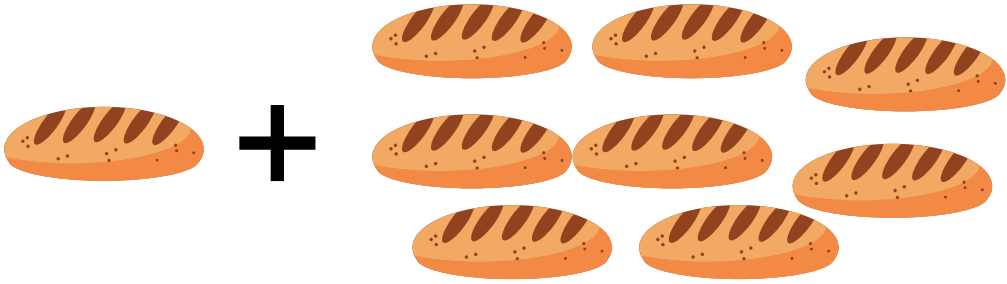

= _____

B.

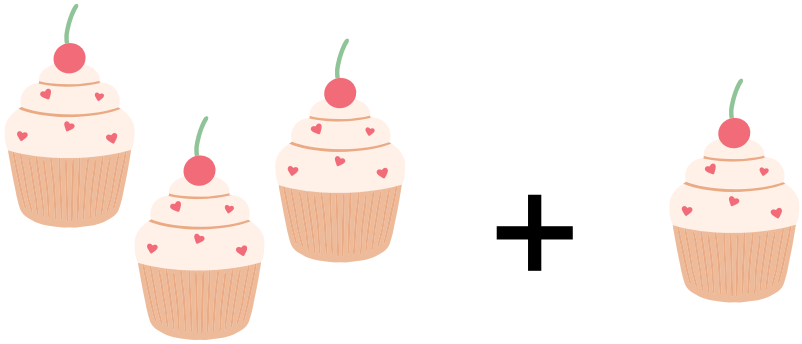

= _____

C.

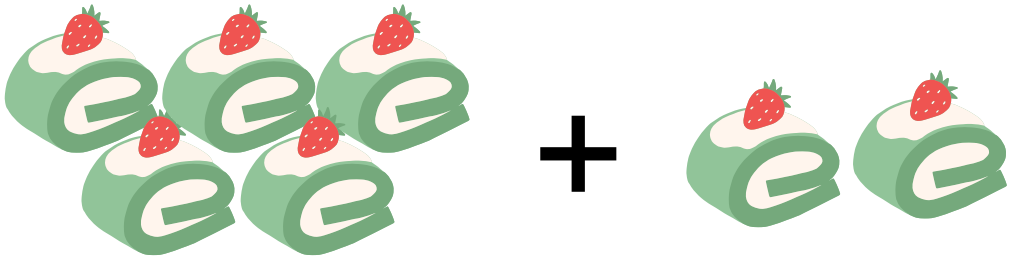

= _____

D.

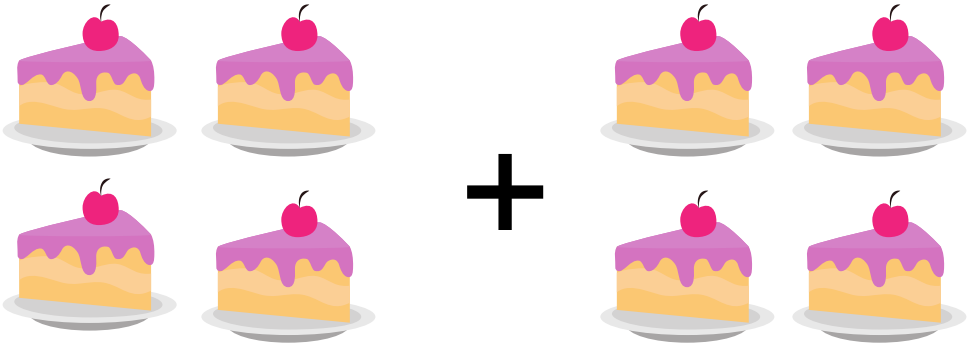

= _____

E.

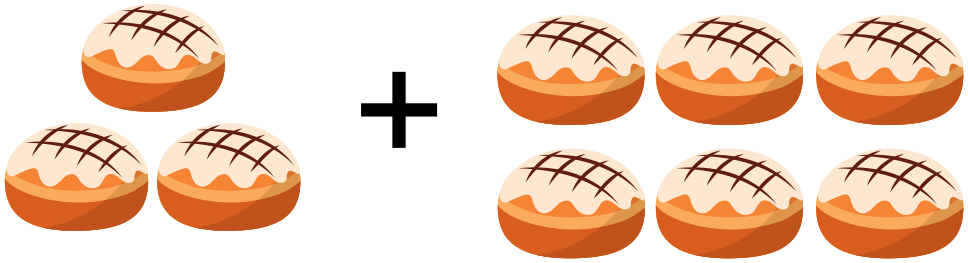

= _____